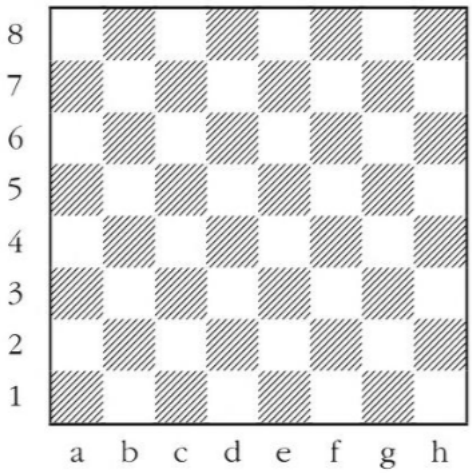

Chess Notation - Learn the names of the Squares

Put an X
on a1
e4
c2
g7
h5
b8

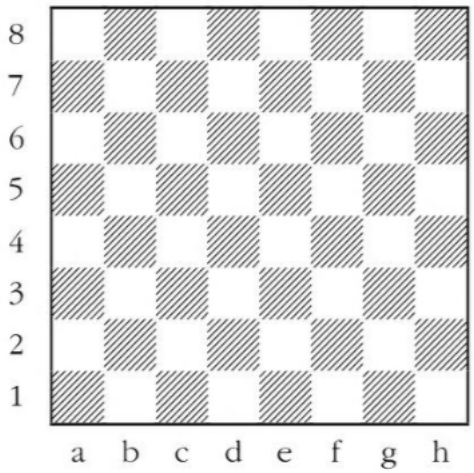

Put an X
on g3
c6
f1
b5
h4
d8

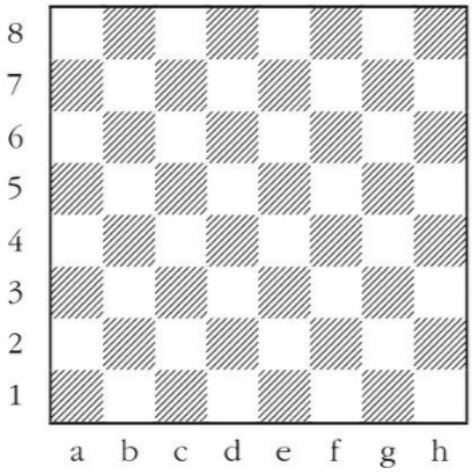

Put an X
on a8
e7
f5
g1
h3

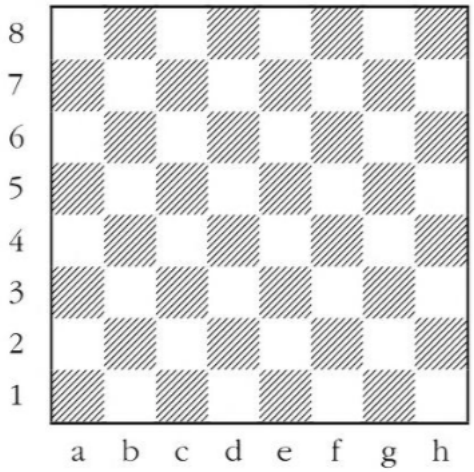

Put an X
on b1
c8
d3
e7
f6
a2

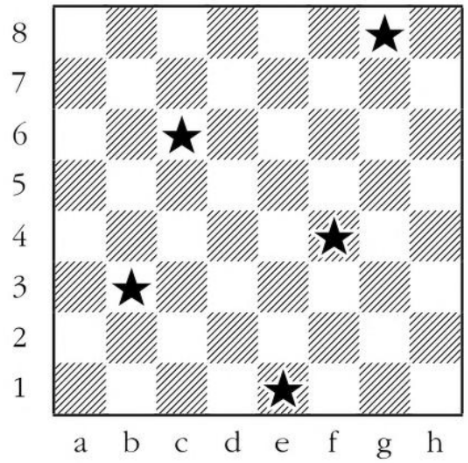

Write the
name of
the
squares
with
stars:

___
___
___
___
___

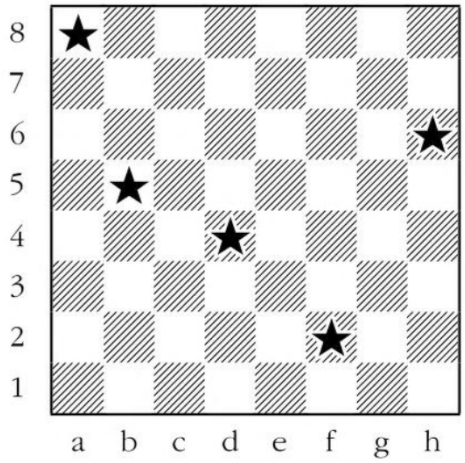

Write the
name of
the
squares
with stars:

___
___
___
___
___